NAME _____ DATE _____

CAMPARING THE NUMBERS

Count the objects and fill in the number bond and place value chart. Complete the sentences to add the tens and ones.

1) 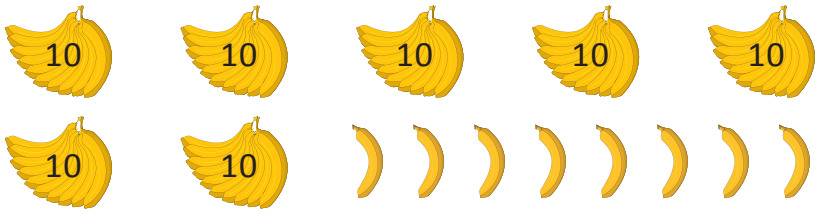

7 x 10 = 70

8 x 1 = 8

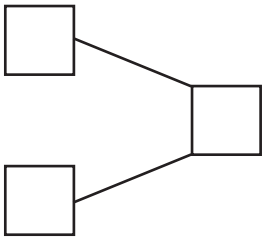

70 + 8 = ____.

How much 78 is more than 70 ? Ans: ____.

---

2) 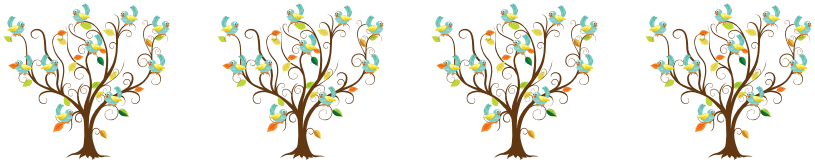

4 x 10 = 40

Tens	Ones

40 + 0 = ____.

How much 40 is more than 40 ? Ans: ____.

---

3) 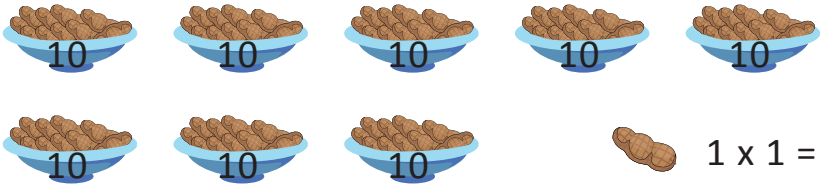

8 x 10 = 80

1 x 1 = 1

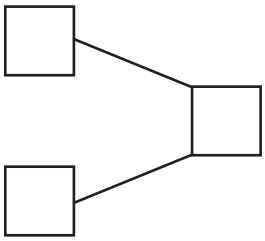

80 + 1 = ____.

How much 81 is more than 80 ? Ans: ____.

---

4) 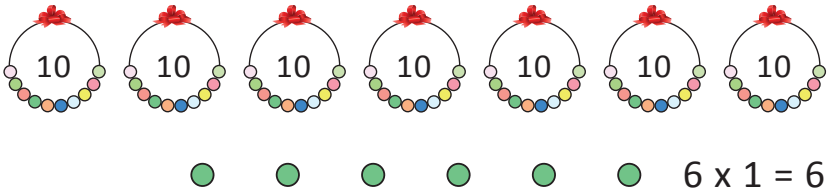

7 x 10 = 70

6 x 1 = 6

Tens	Ones

70 + 6 = ____.

How much 76 is more than 70 ? Ans: ____.

edubuzzkids.com © 2013. All Rights Reserved.